www.PapaCambridge.com

UNIVERSITY OF CAMBRIDGE INTERNATIONAL EXAMINATIONS
International General Certificate of Secondary Education

DESIGN AND TECHNOLOGY **0445/11**

Paper 1 Design **May/June 2010**

1 hour 15 minutes

Candidates answer on the pre-printed A3 Answer Sheets.

Additional Materials: Standard drawing equipment

To be taken together with the optional paper for which you have been entered in one session of 2 hours and 15 minutes.

READ THESE INSTRUCTIONS FIRST

Write your Centre number, candidate number and name in the spaces on **both** printed Answer Sheets.
Write in dark blue or black pen.
You may use a soft pencil for any diagrams, graphs or rough working.
Do not use staples, paper clips, highlighters, glue or correction fluid.

Answer **one** question.
Write/draw your answers in the spaces provided on the Answer Sheets.
You may use a calculator.

At the end of the examination, fasten all your work securely together.
The number of marks is given in brackets [ ] at the end of each question or part question.

This document consists of **4** printed A4 pages and an Insert.

© UCLES 2010

www.PapaCambridge.com

Answer **one** question only on the A3 pre-printed answer sheets provided.

1

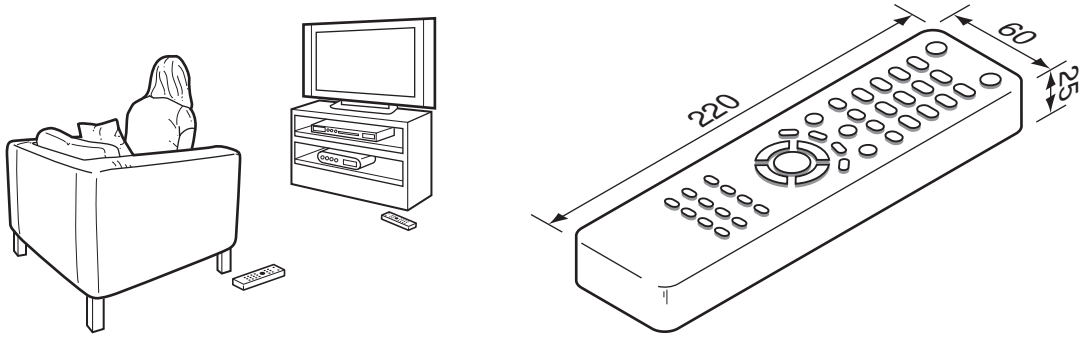

Television and DVD player remote controllers are often misplaced and not at hand when req for use.

Design a device that would store two remote controllers and enable easy access to the user.

(a) List **four** additional points about the function of such a device that you consider to be important. [4]

(b) Use sketches and notes to show **two** methods by which items such as remote controllers could be protected from damage when being stored. [4]

(c) Develop and sketch ideas for the storage device. [12]

(d) Evaluate your ideas and justify why you have chosen **one** idea to develop more fully. [8]

(e) Draw, using a method of your own choice, a full solution to the problem. Include construction details and major dimensions. [12]

(f) Suggest suitable specific materials for your solution and give reasons for your choice. [4]

(g) Outline a method used to manufacture **one** part of your solution in the school workshop. [6]

www.PapaCambridge.com

2

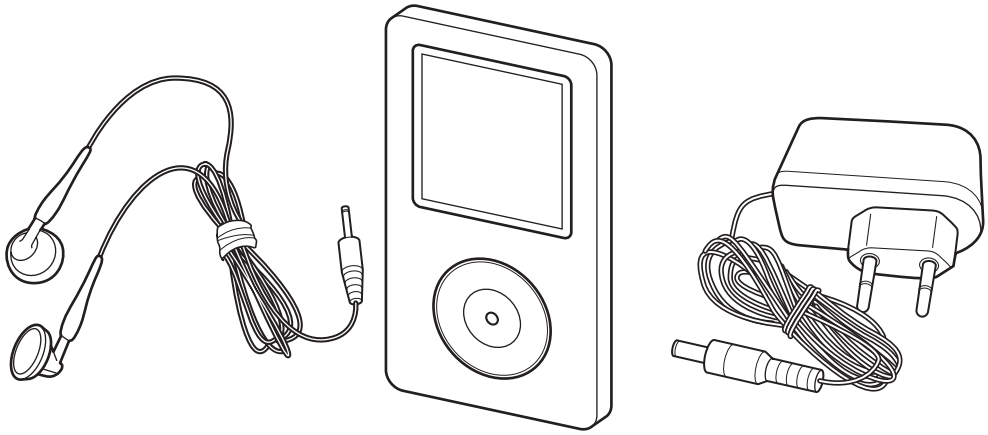

The packaging of items for display in shops can have significant effects on the number of items sold.

Design a lightweight package for the MP3 player and accessories shown. It should be possible to view only the MP3 player when the items are in the package.

(a) List **four** additional points about the function of such a package that you consider to be important. [4]

(b) Use sketches and notes to show **two** methods used, so that contents can be placed into and removed easily from a package. [4]

(c) Develop and sketch ideas for the package. [12]

(d) Evaluate your ideas and justify why you have chosen **one** idea to develop more fully. [8]

(e) Draw, using a method of your own choice, a full solution to the problem. Include construction details and major dimensions. [12]

(f) Suggest suitable specific materials for your solution and give reasons for your choice. [4]

(g) Outline a method of producing a prototype of the package in the school graphics studio. [6]

www.PapaCambridge.com

3

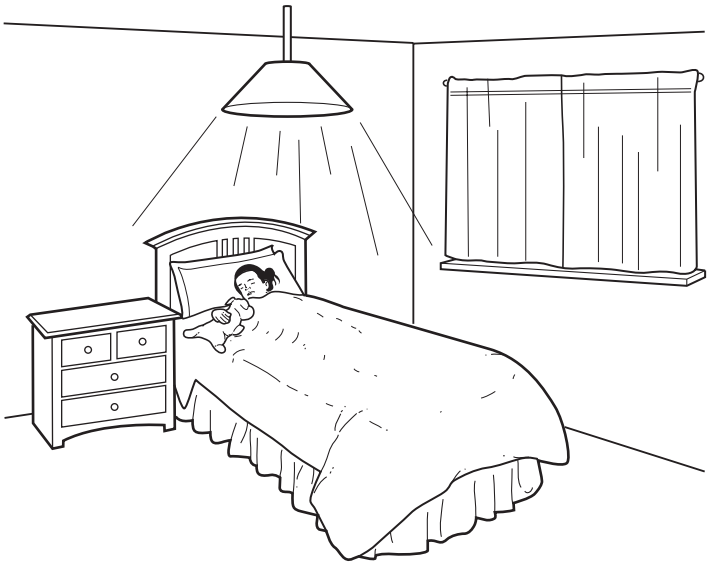

Some young children are afraid of the dark and will go to bed only if a light is left on.

Design a battery powered light that would fit into the bedroom environment of a small child and turn off automatically after a preset time.

(a) List **four** additional points about the function of such a light that you consider to be important. [4]

(b) Draw any **two** types of battery that could be used to power such a light. [4]

(c) Develop and sketch ideas for the light. [12]

(d) Evaluate your ideas and justify why you have chosen **one** idea to develop more fully. [8]

(e) Draw, using a method of your own choice, a full solution to the problem. Include construction details and major dimensions. [12]

(f) Suggest suitable specific materials for your solution and give reasons for your choice. [4]

(g) Outline a method used to manufacture **one** part of your solution in the school workshop. [6]

Permission to reproduce items where third-party owned material protected by copyright is included has been sought and cleared where possible. Every reasonable effort has been made by the publisher (UCLES) to trace copyright holders, but if any items requiring clearance have unwittingly been included the publisher will be pleased to make amends at the earliest possible opportunity.

University of Cambridge International Examinations is part of the Cambridge Assessment Group. Cambridge Assessment is the brand name of University of