www.PapaCambridge.com

UNIVERSITY OF CAMBRIDGE INTERNATIONAL EXAMINATIONS
International General Certificate of Secondary Education

CANDIDATE NAME

CENTRE NUMBER

CANDIDATE NUMBER

3306820156

COMPUTER STUDIES **0420/12**

Paper 1 **May/June 2010**

2 hours 30 minutes

Candidates answer on the Question Paper.

No Additional Materials are required.

READ THESE INSTRUCTIONS FIRST

Write your Centre number, candidate number and name on all the work you hand in.
Write in dark blue or black pen.
You may use a soft pencil for any diagrams, graphs or rough working.
Do not use staples, paper clips, highlighters, glue or correction fluid.
DO **NOT** WRITE IN ANY BARCODES.

Answer **all** questions.
No marks will be awarded for using brand names of software packages or hardware.

At the end of the examination, fasten all your work securely together.
The number of marks is given in brackets [ ] at the end of each question or part question.

For Examiner's Use

This document consists of **19** printed pages and **1** blank page.

© UCLES 2010

UNIVERSITY of CAMBRIDGE International Examinations

www.PapaCambridge.com

For Examiner's Use

1 Explain, with examples where appropriate, the following **five** computer terms.

(a) buffer .....

.....

..... [2]

(b) batch processing .....

.....

..... [2]

(c) e-commerce .....

.....

..... [2]

(d) simulation .....

.....

..... [2]

(e) email .....

.....

..... [2]

www.PapaCambridge.com

For Examiner's

2 A company making televisions has introduced robots to replace the human work force.

(a) Describe **three** effects this would have on the work force.

1 .....

.....

2 .....

.....

3 .....

..... [3]

(b) Give **two** advantages to the company of introducing robots.

1 .....

.....

2 .....

..... [2]

(c) How could the robots be trained to assemble the televisions?

.....

.....

..... [1]

(d) A whole batch of televisions was produced with some of the parts missing. How could this error have been avoided?

.....

.....

..... [1]

www.PapaCambridge.com

For Examiner's

3 State **four** tasks performed at the *analysis stage* in systems analysis.

1 .....

.....

2 .....

.....

3 .....

.....

4 .....

..... [4]

4 Give **four** features of a *Data Protection Act*.

1 .....

.....

2 .....

.....

3 .....

.....

4 .....

..... [4]

www.PapaCambridge.com

For Examiner's

5 A bank is worried about computer crime.

One of their concerns is online access to customer accounts.

(a) How can a customer's access details be discovered by criminals?

.....

.....

.....

.....

..... [2]

(b) Why would a customer using a credit card for online shopping be more of a security risk than a customer using the same card in a shop?

.....

.....

.....

.....

..... [2]

(c) Describe what measures the bank can take to safeguard customer accounts.

.....

.....

.....

.....

..... [2]

www.PapaCambridge.com

For Examiner's

6 An expert system is being developed to help engineers diagnose faults in aero engine

(a) Describe the steps taken to develop this new expert system.

.....

.....

.....

.....

.....

.....

.....

.....

..... [4]

(b) Another method used to identify and rectify faults is to train engineers using *virtual reality systems*.

(i) What is virtual reality?

.....

.....

..... [1]

(ii) What special hardware is used to interface with virtual reality systems?

.....

.....

..... [1]

www.PapaCambridge.com

For Examiner's

7 A screen has been developed to allow the input of data into the following fields: *name*, *sex*, *address*, *date of birth* and *examination results*.

(a) A first attempt at designing the screen is shown below:

Student Records
Student name: …….. Sex: …… **Student address: ……** **…….** **Date of birth: …… / …… / ……** **Exam results: Subjects and Grades**
Type in NEXT to go to next student or BACK to go to previous student: ……

This is not a very good input screen. Give **four** ways in which it could be improved.

1 .....

.....

2 .....

.....

3 .....

.....

4 .....

..... [4]

(b) **(i)** What is verification?

.....

.....

(ii) Which fields should be verified?

.....

..... [3]

www.PapaCambridge.com

For Examiner's

8 A supermarket makes use of barcodes on all its goods as part of its automatic stock system.

(a) Describe how the price is found for each item sold.

.....

.....

.....

.....

..... [2]

(b) The following are steps in the automatic stock control system.

Number the steps in the correct order.

if stock level ≤ minimum stock level	
report printed out for the manager	
stock level reduced by 1	
new stock value written back to file	
more items are ordered automatically	

[4]

9 A factory uses a computer system to store information about customers, spare parts and general administration.

(a) Spare parts can be identified by selecting from diagrams on a computer screen.

Describe what hardware would be needed to allow the parts to be selected in this way.

.....

.....

.....

.....

..... [2]

www.PapaCambridge.com

For Examiner's Use

(b) The factory needs to buy a new printer. It has decided to buy either a dot matrix printer or an inkjet printer. Discuss the advantages and disadvantages of using both types of printer in this application.

Dot matrix printer:

Advantages .....

.....

.....

.....

Disadvantages .....

.....

.....

..... [3]

Inkjet printer:

Advantages .....

.....

.....

.....

Disadvantages .....

.....

.....

..... [3]

www.PapaCambridge.com

For Examiner's

10 A small company runs six cars in its fleet. They have produced a spreadsheet to co running costs over a five month period:

	A	B	C	D	E
1	**Car Identity**	**Total number of km**	**Cost per km ($)**	**Total cost ($)**	**Average cost per month ($)**
2	10001	30 000	1.00	30 000	6 000
3	10002	20 000	4.00	80 000	16 000
4	10003	50 000	1.50	75 000	15 000
5	10004	30 000	2.00	60 000	12 000
6	10005	20 000	2.50	50 000	10 000
7	10006	30 000	1.50	45 000	9 000
8		Averages:	2.08	56 667	11 333

(a) It was decided to print out the spreadsheet formulas from D2 to E8. Using the grid below, show what formulas would be printed:

	D	E
1	**Total cost ($)**	**Average cost per month ($)**
2		
3		
4		
5		
6		
7		
8		

[4]

www.PapaCambridge.com

For Examiner's

(b)

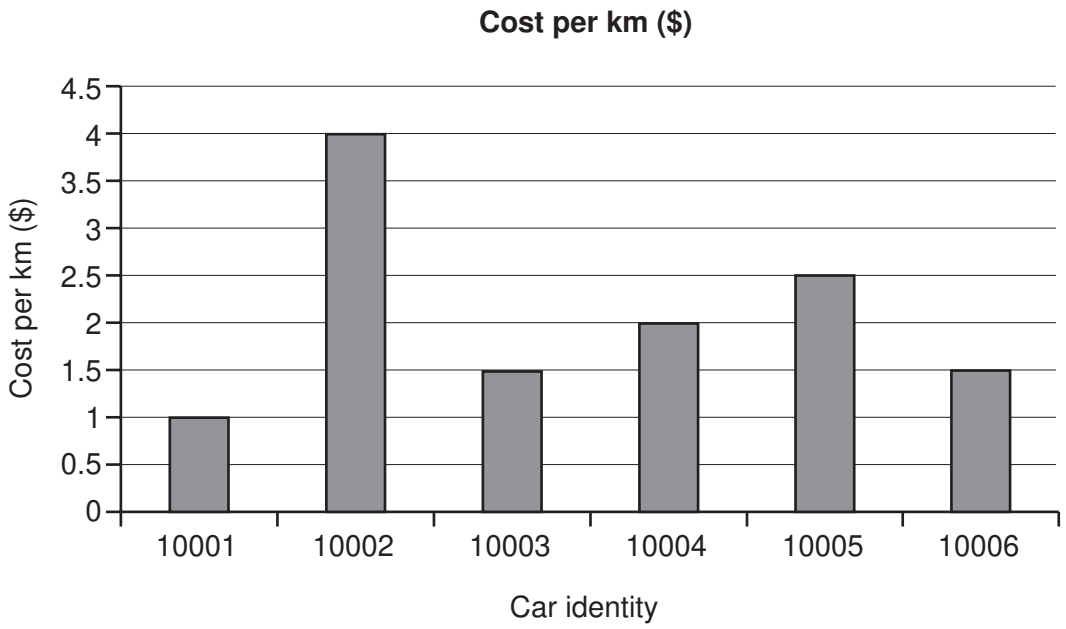

A graph of **Cost per km ($)** was drawn:

(i) Which cells were highlighted to produce this graph?

.....

..... [2]

(ii) Describe how the average value of 2.08 would be shown on the graph.

.....

..... [1]

(c) The data in cell C6 was changed to 3.00.
Which cells would be updated automatically?

.....

..... [2]

www.PapaCambridge.com

For Examiner's

11 A database has been set up showing information about cars:

Car ref	No of doors	Engine (litres)	CO_2 (g/km)	Fuel used (km/litre)	No of cylinders
A	3	1.4	145	15.3	4
B	4	2.0	193	12.3	4
C	5	2.5	231	10.9	6
D	3	2.0	190	11.2	6
E	4	1.3	120	17.5	4
F	5	1.8	180	14.6	4
G	4	3.0	240	9.5	6
H	4	1.2	115	19.7	3

(a) Using **Car ref** only, write down which cars would be output if the following search condition was used:

(**No of doors** = 4) **AND** (**Fuel used (km/litre)** > 15)

.....

..... [2]

(b) Write down a search condition to find out which cars have engines larger than 1.8 litres OR have CO_2 emissions higher than 150 g/km.

.....

..... [2]

(c) The database is sorted in *ascending order* on **Fuel used (km/litre)**. Using **Car ref** only, write down the results of the sort.

.....

..... [2]

www.PapaCambridge.com

For Examiner's Use

12 **(a)** State **two** items of hardware needed to enable a standard computer system to take part in video conferencing.

1 .....

.....

2 .....

..... [2]

(b) State **two** additional items of software that would be needed for the video conferencing to take place.

1 .....

.....

2 .....

..... [2]

(c) Describe **two** potential problems when using video conferencing.

1 .....

.....

2 .....

..... [2]

www.PapaCambridge.com

For Examiner's

13

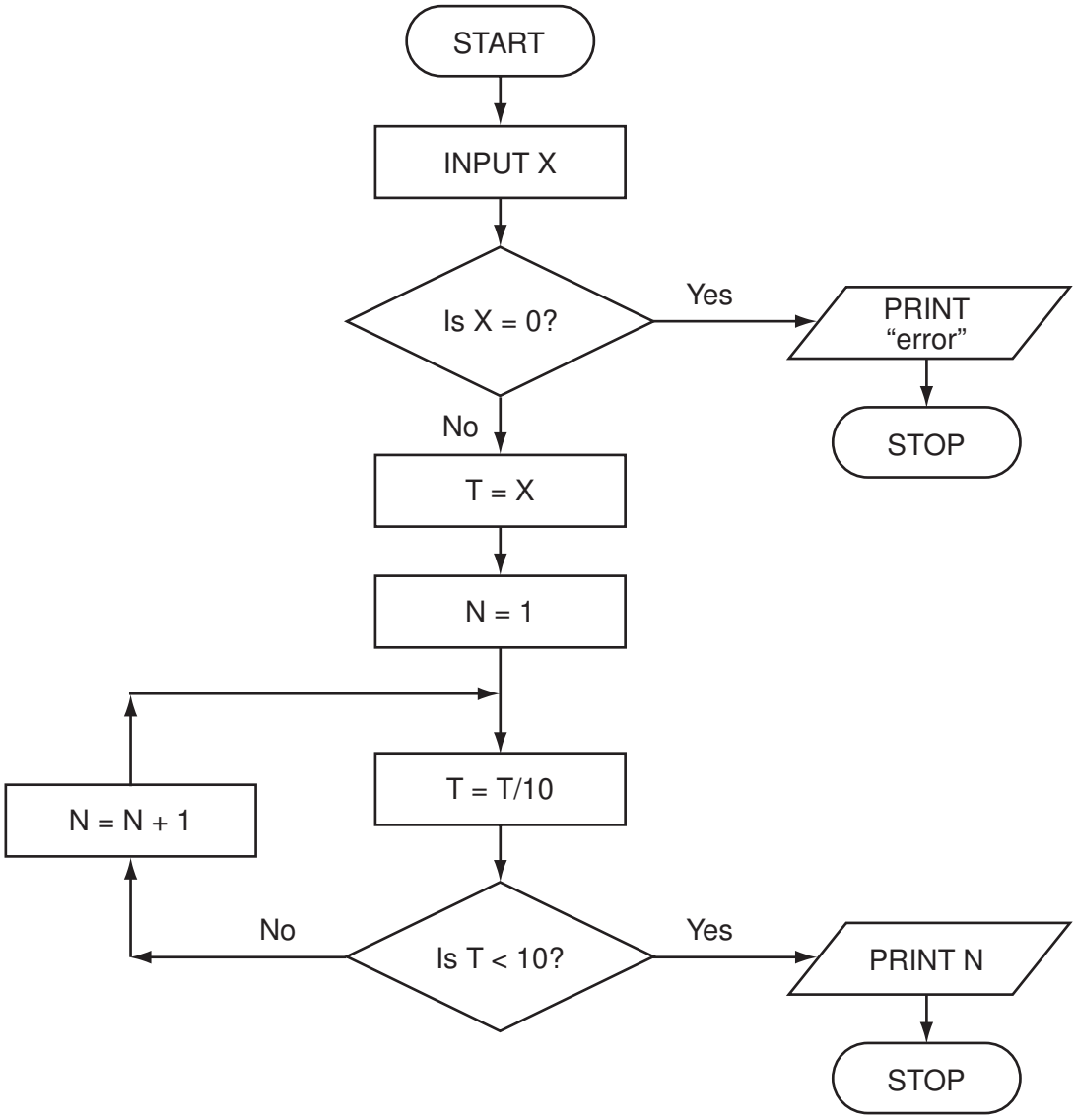

Study the following flowchart very carefully:

What output would you expect if the following data was input into the flowchart?

X	OUTPUT
-150	
540	
0	

[3]

www.PapaCambridge.com

For Examiner's Use

14

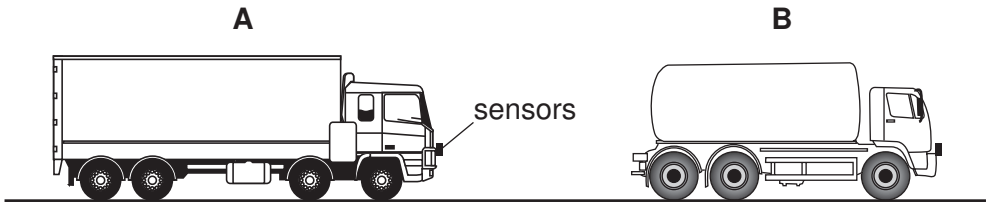

A safety system has been developed to stop vehicles getting too close to each other on the road.

If vehicle **A** gets too close to vehicle **B**, the brakes are automatically applied by a computer system in vehicle **A**.

(a) What type of sensors could be used on the vehicles?

.....

..... [1]

(b) Describe what the safety system does to constantly monitor how close the vehicle is to the vehicles in front and decide when to take action.

.....

.....

.....

.....

.....

.....

.....

.....

..... [4]

(c) Describe **two** potential problems with this safety system.

1 .....

.....

.....

2 .....

.....

..... [2]

www.PapaCambridge.com

15

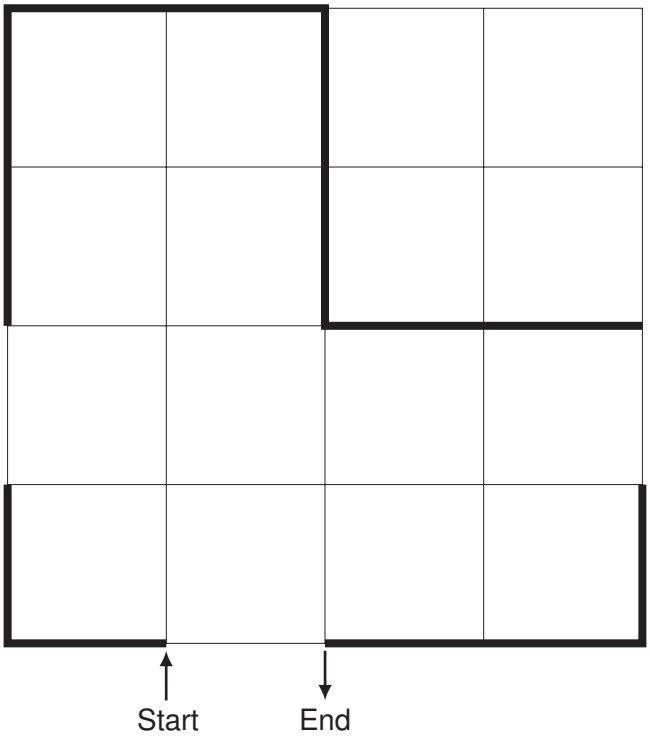

A floor turtle can use the following instructions:

Instruction	Meaning
FORWARD ***d***	Move ***d*** cm forward
BACKWARD ***d***	Move ***d*** cm backward
LEFT ***t***	Turn left ***t*** degrees
RIGHT ***t***	Turn right ***t*** degrees
REPEAT ***n***	Repeat the next set of instructions ***n*** times
ENDREPEAT	End of REPEAT loop
PENUP	Raise the pen
PENDOWN	Lower the pen

(In the following grid, each square is 10 cm by 10 cm.)

www.PapaCambridge.com

Complete the set of instructions to draw the shape (shown in bold lines) by filling blank lines.

For Examiner's

LEFT 90

PENDOWN

FORWARD 10

RIGHT 90

.....

.....

.....

.....

.....

.....

.....

.....

.....

.....

.....

.....

.....

.....

.....

.....

.....

.....

[5]

www.PapaCambridge.com

For Examiner's

16 (a) Write an algorithm, using pseudocode or a flowchart, which:

- inputs 50 numbers
- outputs how many of the numbers were > 100

.....

.....

.....

.....

.....

.....

.....

.....

.....

.....

.....

.....

.....

.....

.....

.....

.....

..... [3]

www.PapaCambridge.com

For
iner's

(b) Write an algorithm, using pseudocode or a flowchart, which:

- inputs 100 numbers
- finds the average of the input numbers
- outputs the average

.....

.....

.....

.....

.....

.....

.....

.....

.....

.....

.....

.....

.....

.....

.....

.....

..... [3]

BLANK PAGE

www.PapaCambridge.com

Permission to reproduce items where third-party owned material protected by copyright is included has been sought and cleared where possible. Every reasonable effort has been made by the publisher (UCLES) to trace copyright holders, but if any items requiring clearance have unwittingly been included, the publisher will be pleased to make amends at the earliest possible opportunity.

University of Cambridge International Examinations is part of the Cambridge Assessment Group. Cambridge Assessment is the brand name of University of