UNIVERSITY OF CAMBRIDGE INTERNATIONAL EXAMINATIONS
General Certificate of Education
Advanced Subsidiary Level and Advanced Level

CHEMISTRY **9701/11**

Paper 1 Multiple Choice **May/June 2013**

1 hour

Additional Materials: Multiple Choice Answer Sheet
Soft clean eraser
Soft pencil (type B or HB is recommended)
Data Booklet

READ THESE INSTRUCTIONS FIRST

Write in soft pencil.
Do not use staples, paper clips, highlighters, glue or correction fluid.
Write your name, Centre number and candidate number on the Answer Sheet in the spaces provided unless this has been done for you.
DO **NOT** WRITE IN ANY BARCODES.

There are **forty** questions on this paper. Answer **all** questions. For each question there are four possible answers **A**, **B**, **C** and **D**.
Choose the **one** you consider correct and record your choice in **soft pencil** on the separate Answer Sheet.

Read the instructions on the Answer Sheet very carefully.

Each correct answer will score one mark. A mark will not be deducted for a wrong answer.
Any rough working should be done in this booklet.
Electronic calculators may be used.

This document consists of **14** printed pages and **2** blank pages.

© UCLES 2013

Section A

For each question there are four possible answers, **A**, **B**, **C**, and **D**. Choose the **one** you consider to be correct.

1 Solutions containing chlorate(I) ions are used as household bleaches and disinfectants. These solutions decompose on heating as shown.

$$3ClO^- \rightarrow ClO_3^- + 2Cl^-$$

Which oxidation state is shown by chlorine in each of these three ions?

	ClO^-	ClO_3^-	Cl^-
A	+1	+3	–1
B	–1	+3	+1
C	+1	+5	–1
D	–1	+5	+1

2 A mixture of 10 cm^3 of methane and 10 cm^3 of ethane was sparked with an excess of oxygen. After cooling to room temperature, the residual gas was passed through aqueous potassium hydroxide.

All gas volumes were measured at the same temperature and pressure.

What volume of gas was absorbed by the alkali?

A 15 cm^3 **B** 20 cm^3 **C** 30 cm^3 **D** 40 cm^3

3

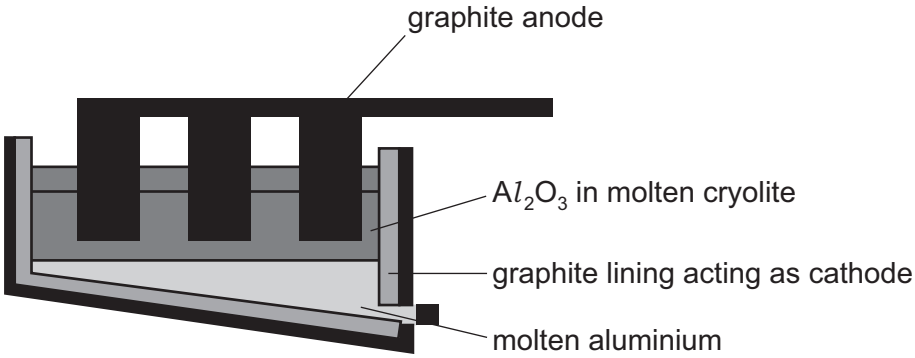

The diagram shows an electrolytic cell for the extraction of aluminium.

Which statement is correct?

A Aluminium ions are oxidised in this process.

B Aluminium is liberated at the anode by the reaction $Al^{3+} + 3e^- \rightarrow Al$.

C Cryolite is purified aluminium oxide.

D The graphite anode burns away.

4 *Use of the Data Booklet is relevant to this question.*

The elements radon (Rn), francium (Fr) and radium (Ra) have proton numbers 86, 87 and 88 respectively.

What is the order of their first ionisation energies?

	least endothermic →		most endothermic
A	Fr	Ra	Rn
B	Fr	Rn	Ra
C	Ra	Fr	Rn
D	Rn	Ra	Fr

5 In which species are the numbers of protons, neutrons and electrons all different?

A $^{27}_{13}Al$ **B** $^{35}_{17}Cl^{-}$ **C** $^{32}_{16}S^{2-}$ **D** $^{39}_{19}K^{+}$

6 An experiment is set up to measure the rate of hydrolysis of ethyl ethanoate.

$$CH_3CO_2C_2H_5 + H_2O \rightleftharpoons CH_3CO_2H + C_2H_5OH$$

The hydrolysis is found to be slow in neutral aqueous solution but it proceeds at a measurable rate when the solution is acidified with hydrochloric acid.

What is the function of the hydrochloric acid?

A to dissolve the ethyl ethanoate

B to ensure that the reaction reaches equilibrium

C to increase the reaction rate by catalytic action

D to suppress ionisation of the ethanoic acid formed

7

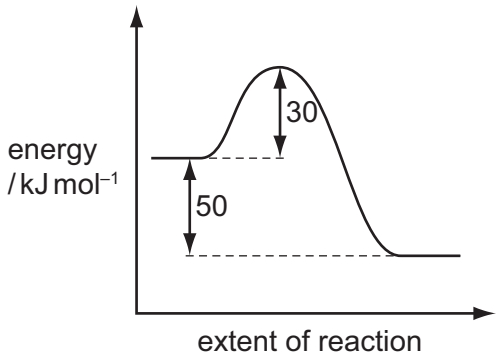

The reaction pathway for a reversible reaction is shown below.

Which statement is correct?

A The activation energy of the reverse reaction is +80 kJ mol^{-1}.

B The enthalpy change for the forward reaction is +30 kJ mol^{-1}.

C The enthalpy change for the forward reaction is +50 kJ mol^{-1}.

D The enthalpy change for the reverse reaction is +30 kJ mol^{-1}.

8 Why does the rate of a gaseous reaction increase when the pressure is increased at a constant temperature?

A More particles have energy that exceeds the activation energy.

B The particles have more space in which to move.

C The particles move faster.

D There are more frequent collisions between particles.

9 Which would behave the **least** like an ideal gas at room temperature?

A carbon dioxide

B helium

C hydrogen

D nitrogen

10 The general gas equation can be used to calculate the M_r value of a gas.

For a sample of a gas of mass m g, which expression will give the value of M_r?

A $M_r = \frac{mpV}{RT}$ **B** $M_r = \frac{pVRT}{m}$ **C** $M_r = \frac{mRT}{pV}$ **D** $M_r = \frac{pV}{mRT}$

© UCLES 2013

11 A solution of Sn^{2+} ions will reduce an acidified solution of MnO_4^- ions to Mn^{2+} ions. The Sn^{2+} ions are oxidised to Sn^{4+} ions in this reaction.

How many moles of Mn^{2+} ions are formed when a solution containing 9.5 g of $SnCl_2$ (M_r: 190) is added to an excess of acidified $KMnO_4$ solution?

A 0.010 **B** 0.020 **C** 0.050 **D** 0.125

12 *Use of the Data Booklet is relevant to this question.*

This question should be answered using bond enthalpy data. The equation for the complete combustion of methane is given below.

$$CH_4 + 2O_2 \rightarrow CO_2 + 2H_2O$$

What is the enthalpy change of combustion of methane?

A $-1530\,kJ\,mol^{-1}$

B $-1184\,kJ\,mol^{-1}$

C $-770\,kJ\,mol^{-1}$

D $-688\,kJ\,mol^{-1}$

13 In which row of the table are all statements comparing the compounds of magnesium and barium correct?

	solubility of hydroxides		solubility of sulfates	
	solubility of magnesium hydroxide	solubility of barium hydroxide	solubility of magnesium sulfate	solubility of barium sulfate
A	higher	lower	higher	lower
B	higher	lower	lower	higher
C	lower	higher	higher	lower
D	lower	higher	lower	higher

14 What happens when iodine solution is added to a solution of sodium bromide?

A A reaction occurs without changes in oxidation state.

B Bromide ions are oxidised, iodine atoms are reduced.

C Bromide ions are reduced, iodine atoms are oxidised.

D No reaction occurs.

15 Element 85, astatine, is in Group VII. Concentrated sulfuric acid is added to sodium astatide. The mixture of products includes astatine, hydrogen astatide, hydrogen sulfide, and sodium sulfate.

Which product is formed by the oxidation of one of the constituents of sodium astatide?

A astatine

B hydrogen astatide

C hydrogen sulfide

D sodium sulfate

16 *Use of the Data Booklet is relevant to this question.*

Magnesium nitrate, $Mg(NO_3)_2$, will decompose when heated to give a white solid and a mixture of gases. One of the gases released is an oxide of nitrogen, X.

7.4 g of anhydrous magnesium nitrate is heated until no further reaction takes place.

What mass of X is produced?

A 1.5 g **B** 2.3 g **C** 3.0 g **D** 4.6 g

17 Y is a salt of one of the halogens chlorine, bromine, iodine, or astatine (element 85).

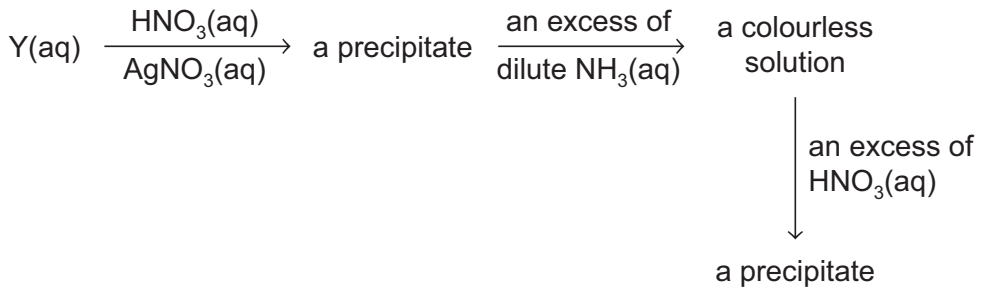

The reaction scheme shows a series of reactions using a solution of Y as the starting reagent.

What could Y be?

A sodium chloride

B sodium bromide

C potassium iodide

D potassium astatide

18 Sulfur trioxide is manufactured from sulfur dioxide and oxygen, using the Contact process.

Which condition affects the value of the equilibrium constant, K_c?

A adjusting the temperature

B increasing the pressure

C removing SO_3 from the equilibrium mixture

D using a catalyst

19 Which reagent, when mixed and heated with ammonium sulfate, liberates ammonia?

A aqueous bromine

B dilute hydrochloric acid

C limewater

D potassium dichromate(VI) in acidic solution

20 The following compounds are found in the seaweed *Asparagopsis taxiformis*.

Which compound could show **both** *cis-trans* isomerism and optical isomerism?

A

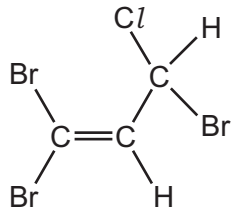

B

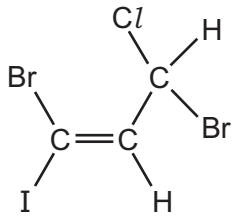

C

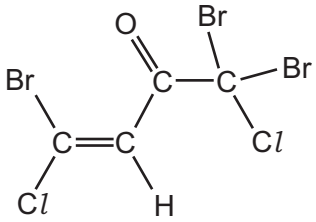

D

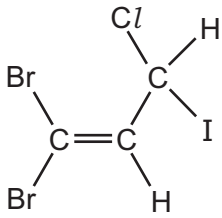

21 Lactic acid (2-hydroxypropanoic acid), $CH_3CH(OH)CO_2H$, is found in sour milk.

Which reaction could occur with lactic acid?

A $CH_3CH(OH)CO_2H + CH_3OH \rightarrow CH_3CH(OCH_3)CO_2H + H_2O$

B $CH_3CH(OH)CO_2H + HCO_2H \rightarrow CH_3CH(O_2CH)CO_2H + H_2O$

C $CH_3CH(OH)CO_2H + NaHCO_3 \rightarrow CH_3CH(ONa)CO_2H + H_2O + CO_2$

D $CH_3CH(OH)CO_2H + Cl_2 \rightarrow CH_3CH(Cl)CO_2H + HOCl$

22 Bromine reacts with ethene to form 1,2-dibromoethane.

What is the correct description of the organic intermediate in this reaction?

A It has a negative charge.

B It is a free radical.

C It is a nucleophile.

D It is an electrophile.

23 Chloroethane can be used to make sodium propanoate.

chloroethane $\rightarrow$ Q $\rightarrow$ sodium propanoate

The intermediate, Q, is hydrolysed with boiling aqueous sodium hydroxide, to give sodium propanoate.

Which reagent would produce the intermediate, Q, from chloroethane?

A concentrated ammonia solution

B dilute sulfuric acid

C hydrogen cyanide

D potassium cyanide

24 Aqueous sodium hydroxide reacts with 1-bromopropane to give propan-1-ol.

How should the first step in the mechanism be described?

A by a curly arrow from a lone pair on the OH^- ion to the $C^{\delta+}$ atom of 1-bromopropane

B by a curly arrow from the $C^{\delta+}$ atom of 1-bromopropane to the OH^- ion

C by a curly arrow from the C–Br bond to the C atom

D by the homolytic fission of the C–Br bond

25 Pentane, C_5H_{12}, is reacted with chlorine in the presence of ultraviolet light. A compound R is found in the products. R has molecular formula $C_5H_{10}Cl_2$. Each molecule of R contains **one** chiral carbon atom.

Which two atoms of the pentane chain could be bonded to chlorine atoms in this isomer?

A 1 and 3 **B** 1 and 5 **C** 2 and 3 **D** 2 and 4

26 *Use of the Data Booklet is relevant to this question.*

2.30 g of ethanol were mixed with an excess of aqueous acidified potassium dichromate(VI). The reaction mixture was then boiled under reflux for one hour. The desired organic product was then collected by distillation. The yield of product was 60.0 %.

What mass of product was collected?

A 1.32 g **B** 1.38 g **C** 1.80 g **D** 3.20 g

27

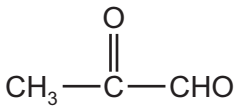

Burnt sugar has a characteristic smell caused partly by the following compound.

This compound contains two functional groups.

Which reagent will react with **only one** of the functional groups?

A acidified potassium dichromate(VI)

B 2,4-dinitrophenylhydrazine

C hydrogen cyanide

D sodium hydroxide

28

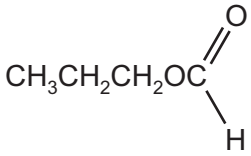

The structural formula of a compound **X** is shown below.

What is the name of compound **X** and how does its boiling point compare with that of butanoic acid?

	name of **X**	boiling point of **X**
A	methyl propanoate	higher
B	methyl propanoate	lower
C	propyl methanoate	higher
D	propyl methanoate	lower

29 Synthetic resins, plasticisers and many other chemicals can be made by polymerisation of a variety of monomers including prop-2-en-1-ol, $CH_2{=}CHCH_2OH$.

Which structure represents the repeat unit in poly(prop-2-en-1-ol)?

A $-CH_2-CH-CH_2-OH-$

B $-CH_2-CH(CH_2OH)-$

C $-CH{=}C(CH_2OH)-$

D $-CH_2-CH-CH_2(OH)-$

30 Some vegetable oils contain 'trans fats' that are associated with undesirable increases in the amount of cholesterol in the blood.

In the diagrams below, R_1 and R_2 are different hydrocarbon chains.

Which diagram correctly illustrates an optically active 'trans fat'?

A

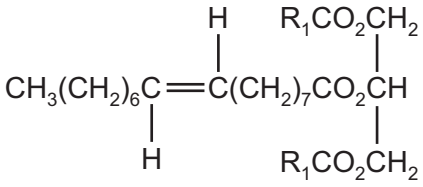

B

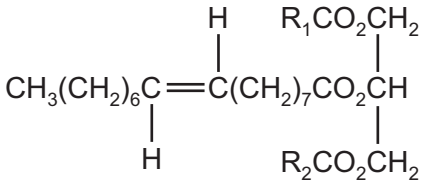

C

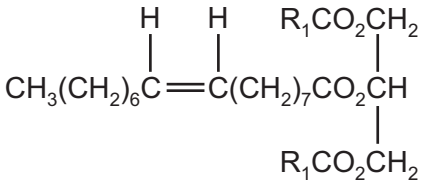

D

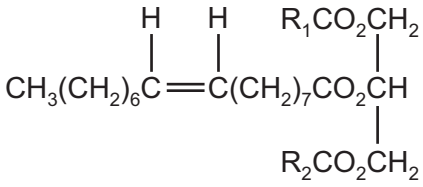

Section B

For each of the questions in this section, one or more of the three numbered statements **1** to **3** may be correct.

Decide whether each of the statements is or is not correct (you may find it helpful to put a tick against the statements that you consider to be correct).

The responses **A** to **D** should be selected on the basis of

A	B	C	D
1, 2 and **3** are correct	**1** and **2** only are correct	**2** and **3** only are correct	**1** only is correct

No other combination of statements is used as a correct response.

31 *Use of the Data Booklet is relevant to this question.*

Free-radicals play an important part in reactions involving the destruction of the ozone layer and the substitution of alkanes by chlorine.

Some free-radicals contain two unpaired electrons. Such species are called diradicals.

Which species are diradicals?

1 O

2 C*l*

3 CH_3

32 The Group II metals have higher melting points than the Group I metals.

Which factors could contribute towards the higher melting points?

1 There are smaller interatomic distances in the metallic lattices of the Group II metals.

2 More electrons are available from each Group II metal atom for bonding the atom into the metallic lattice.

3 Group II metals have a higher first ionisation energy than the corresponding Group I metal.

33 Valence shell electron pair repulsion theory should be used to answer this question.

Which species are trigonal planar?

1 BH_3

2 CH_3^+

3 PH_3

The responses **A** to **D** should be selected on the basis of

A	B	C	D
1, **2** and **3** are correct	**1** and **2** only are correct	**2** and **3** only are correct	**1** only is correct

No other combination of statements is used as a correct response.

34

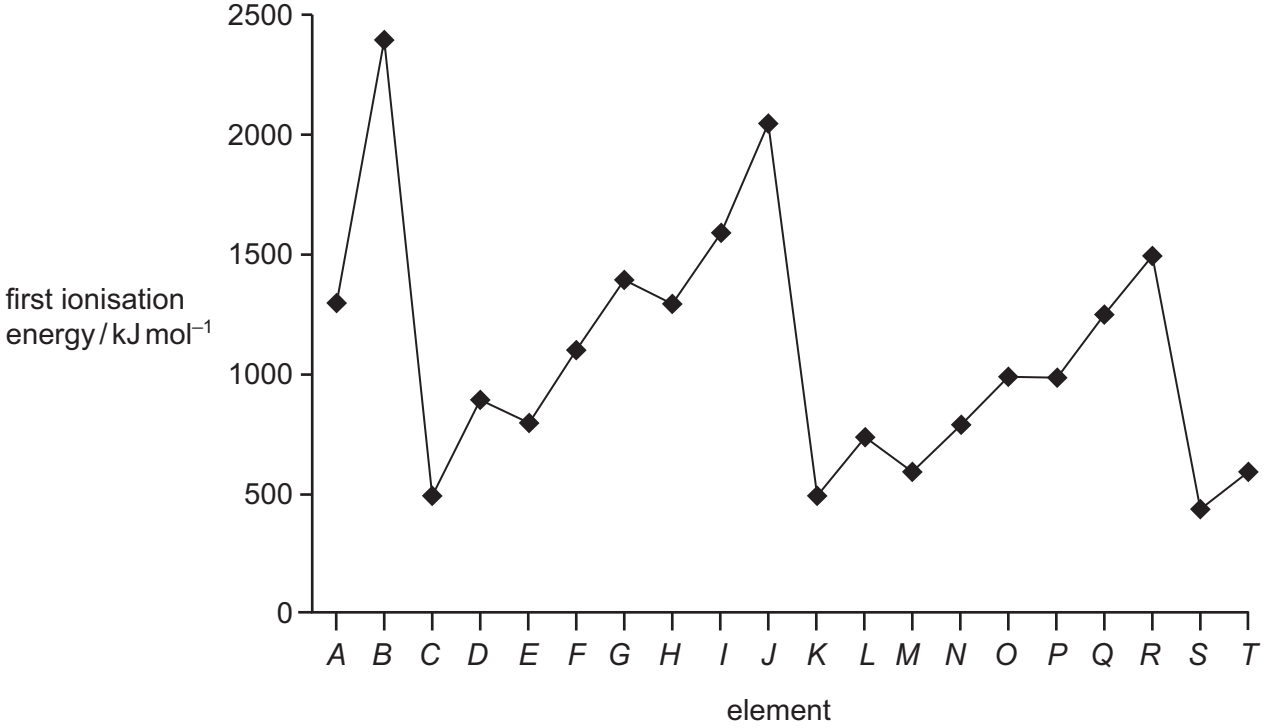

The first ionisation energies of twenty successive elements in the Periodic Table are represented in the graph.

The letters given are not the normal symbols for these elements.

Which statements about this graph are correct?

1 Elements *B*, *J* and *R* are in Group 0 of the Periodic Table.

2 Atoms of elements *D* and *L* contain two electrons in their outer shells.

3 Atoms of elements *G* and *O* contain a half-filled p subshell.

35 Solids **W**, **X**, **Y** and **Z** are compounds of two different Group II metals. Some of their applications are described below.

Compound **W** is used as a refractory lining material in kilns.

Compound **X** is used as a building material. It can also be heated in a kiln to form compound **Y**. When **Y** is hydrated, it forms compound **Z** which is used agriculturally to treat soils.

Which statements about these compounds are correct?

1 More acid is neutralised by 1 g of **W** than by 1 g of **X**.

2 The metallic element in **W** reacts with water more quickly than the metallic element in **Y**.

3 Adding **Z** to a soil decreases the pH of the soil.

36 When a red-hot platinum wire is plunged into a test tube of hydrogen iodide, the gas is decomposed into its elements. If the experiment is repeated with hydrogen chloride, no change occurs.

Which factors contribute to this behaviour?

1 the strength of the hydrogen-halogen bond

2 the size of the halogen atom

3 the standard enthalpy of formation, $\Delta H_f^{\ominus}$, of each of the products of decomposition

37 Which molecules would be present in the mixture produced by the photochemical chlorination of methane?

1 hydrogen

2 hydrogen chloride

3 dichloromethane

38 In which reactions is the organic compound oxidised by the given reagent?

1 CH_3CH_2CHO + Fehling's reagent

2 $CH_3CH_2CH_2CHO$ + Tollens' reagent

3 CH_3CHO + 2,4-dinitrophenylhydrazine reagent

The responses **A** to **D** should be selected on the basis of

A	B	C	D
1, **2** and **3** are correct	**1** and **2** only are correct	**2** and **3** only are correct	**1** only is correct

No other combination of statements is used as a correct response.

39

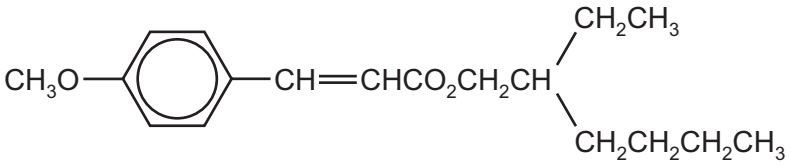

A sun protection cream contains the following ester as its active ingredient.

Which substances are present in the products of its hydrolysis by aqueous sodium hydroxide?

1 $CH_3CH_2CH_2CH_2CH(CH_2CH_3)CH_2OH$

2 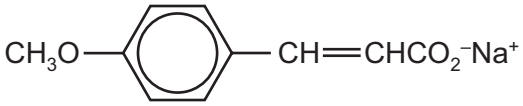

3 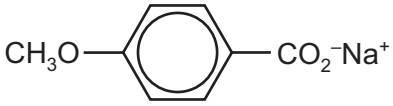

40 Which reagents, when used in an excess, can be used to make sodium lactate, $CH_3CH(OH)CO_2Na$, from lactic acid, $CH_3CH(OH)CO_2H$?

1 Na

2 $NaHCO_3$

3 NaOH

BLANK PAGE

BLANK PAGE

Permission to reproduce items where third-party owned material protected by copyright is included has been sought and cleared where possible. Every reasonable effort has been made by the publisher (UCLES) to trace copyright holders, but if any items requiring clearance have unwittingly been included, the publisher will be pleased to make amends at the earliest possible opportunity.

University of Cambridge International Examinations is part of the Cambridge Assessment Group. Cambridge Assessment is the brand name of University of Cambridge Local Examinations Syndicate (UCLES), which is itself a department of the University of Cambridge.

© UCLES 2013